Forlaget Pingo

PingoMat

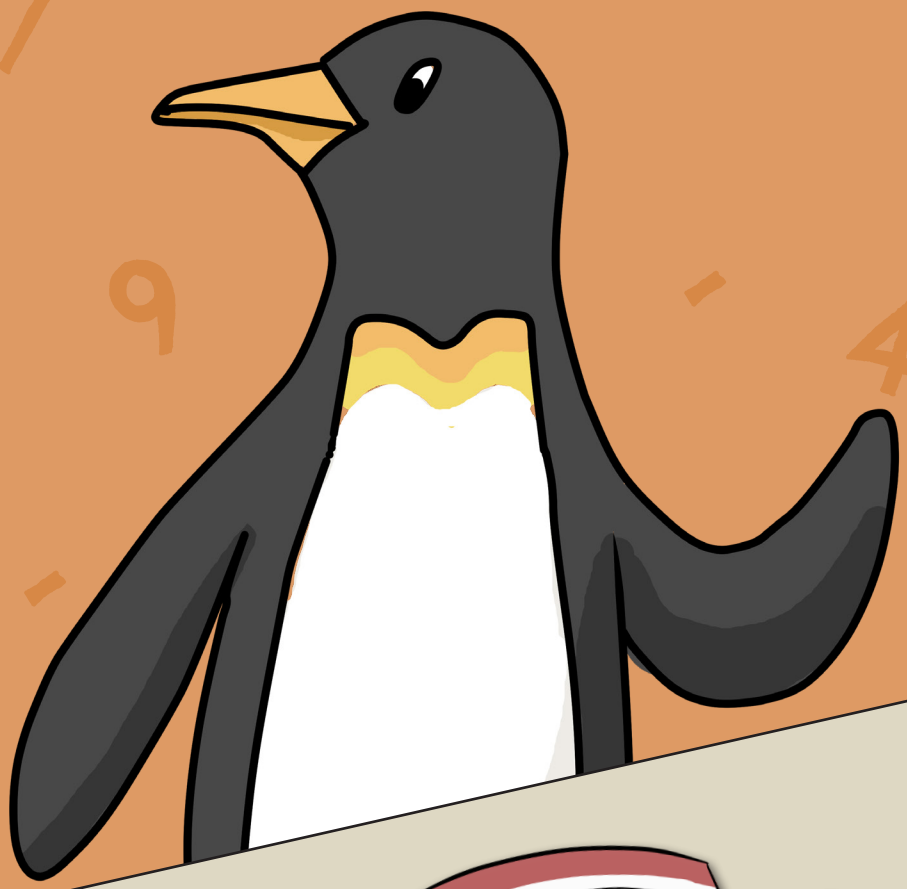

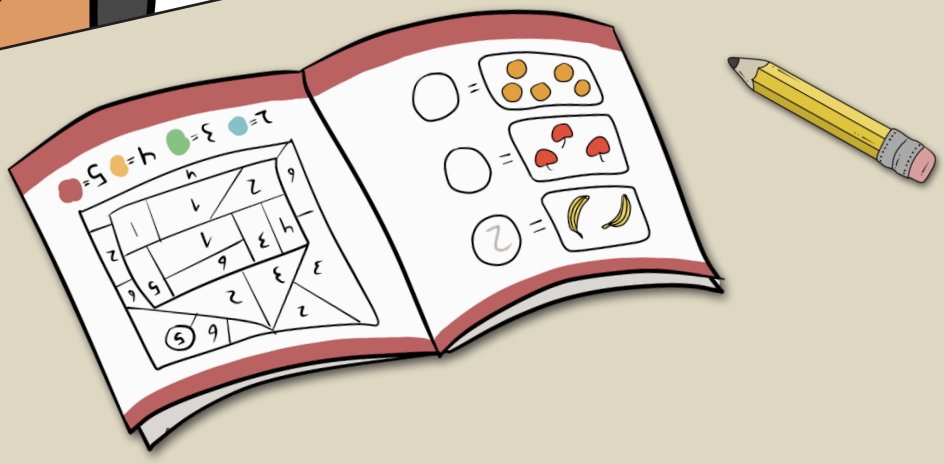

3

Navn og klasse

Sæt streg mellem tallene. Start ved 20 og tæl helt frem til 50.

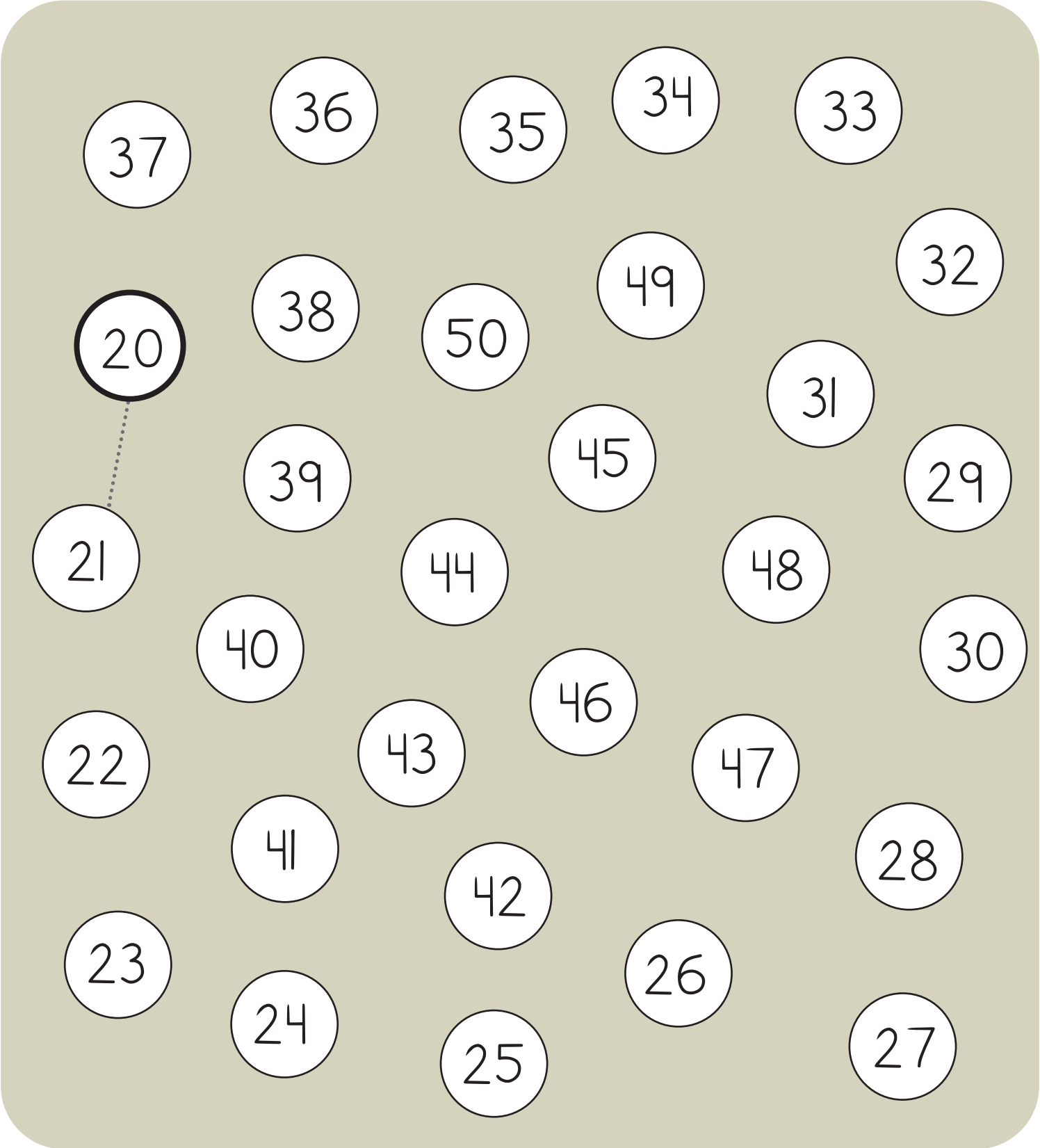

Tegn streg fra prik til prik. Start ved 1 og fortsæt i tallenes rækkefølge.

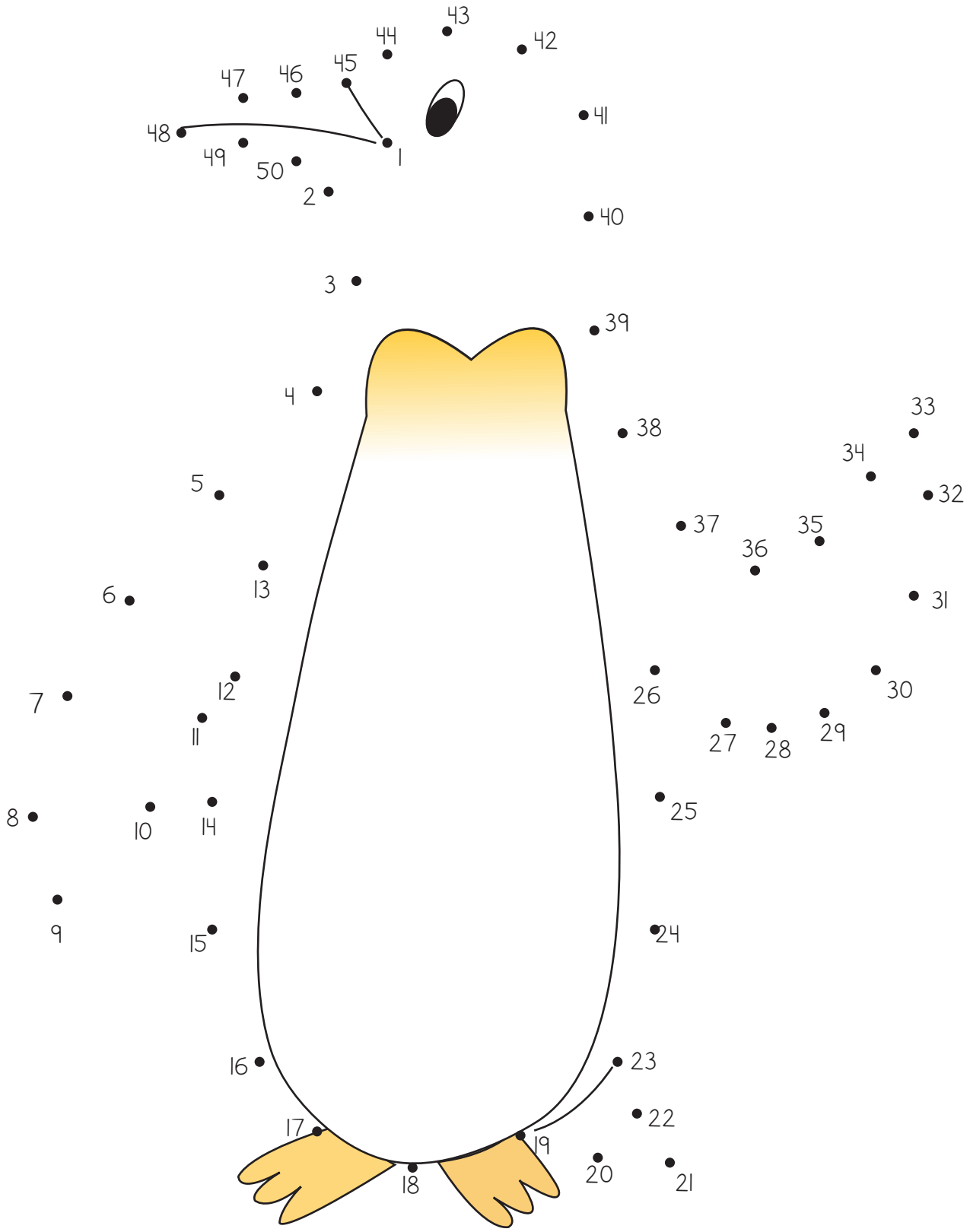

Tæl **baglæns**. Skriv de manglende tal.

25

30

35

40

45

50

20 21 22 23 24 25 26 27 28 29 30 31 32 33 34 35 36 37 38 39 40 41 42 43 44 45 46 47 48 49 50

Skriv de manglende tal. Husk at tælle 2 frem.

0	2	4		
10	12	14		
20		24	26	
30	32			
40				

50

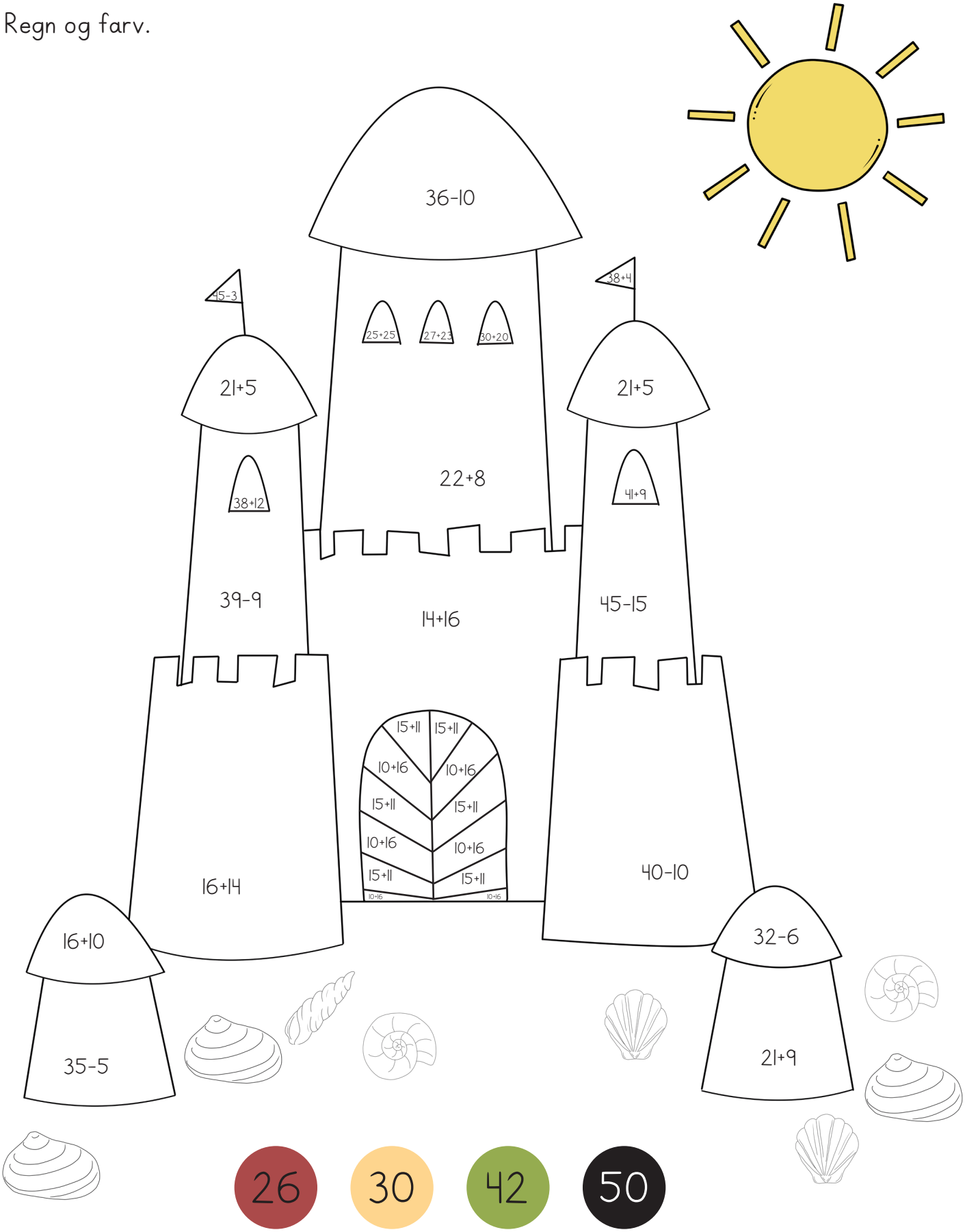

Regn og farv.

36-10
45-3
38+4
25+25
27+23
30+20
21+5
21+5
22+8
38+12
41+9
39-9
14+16
45-15
15+11
15+11
10+16
10+16
15+11
15+11
10+16
10+16
15+11
15+11
10+16
10+16
16+14
40-10
16+10
32-6
35-5
21+9
26
30
42
50

Hop og skriv tallene.

Hop 2

40 42

Hop 4

26 30

Hop 5

12 17

Hop 10

10 20

Plus tallene. Både lodret og vandret.

16	14	
8	10	
		+

SÅDAN GØR DU

8	+	3	=	11
+		+		
5	+	9	=	14
=		=		
13		12		

25	3	28
5	18	23
30	21	+

11	20	
25	5	
		+

10	20	
15	30	
		+

18	8	10
7	30	4
11	5	+

20	9	
8	40	
		+

17	9	
7	21	
		+

Minus tallene. Både lodret og vandret.

SÅDAN GØR DU

8	−	3	=	5
−		−		
5	−	2	=	3
=		=		
3		1		

24	14	
12	10	
		−

50	30	20
20	10	10
30	20	−

20	5	
10	4	
		−

15	10	
9	6	
		−

18	8	
10	7	
		−

30	10	
20	5	
		−

45	10	
5	4	
		−

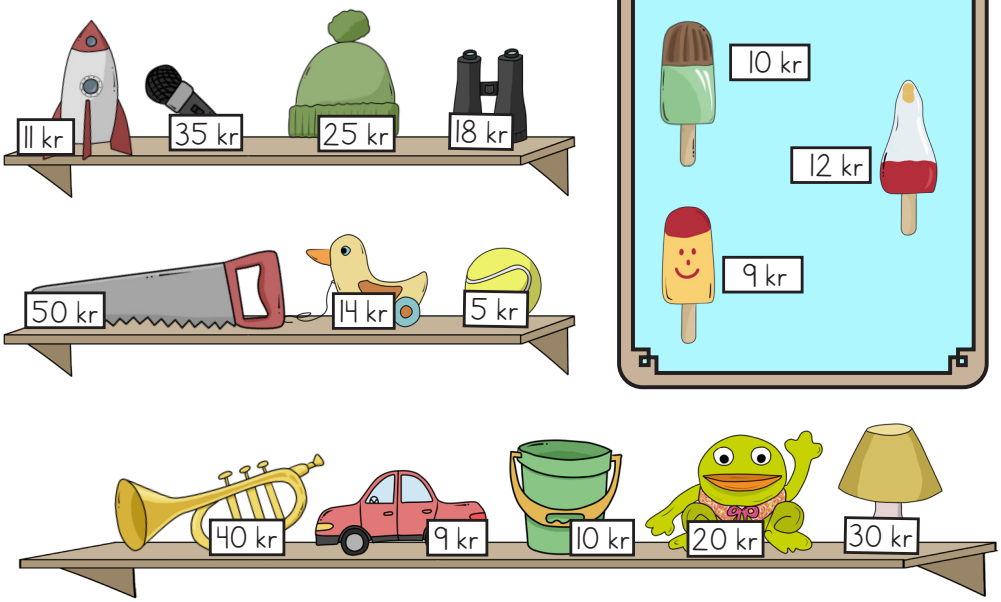

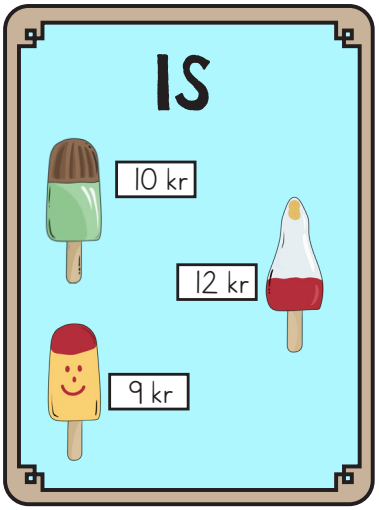

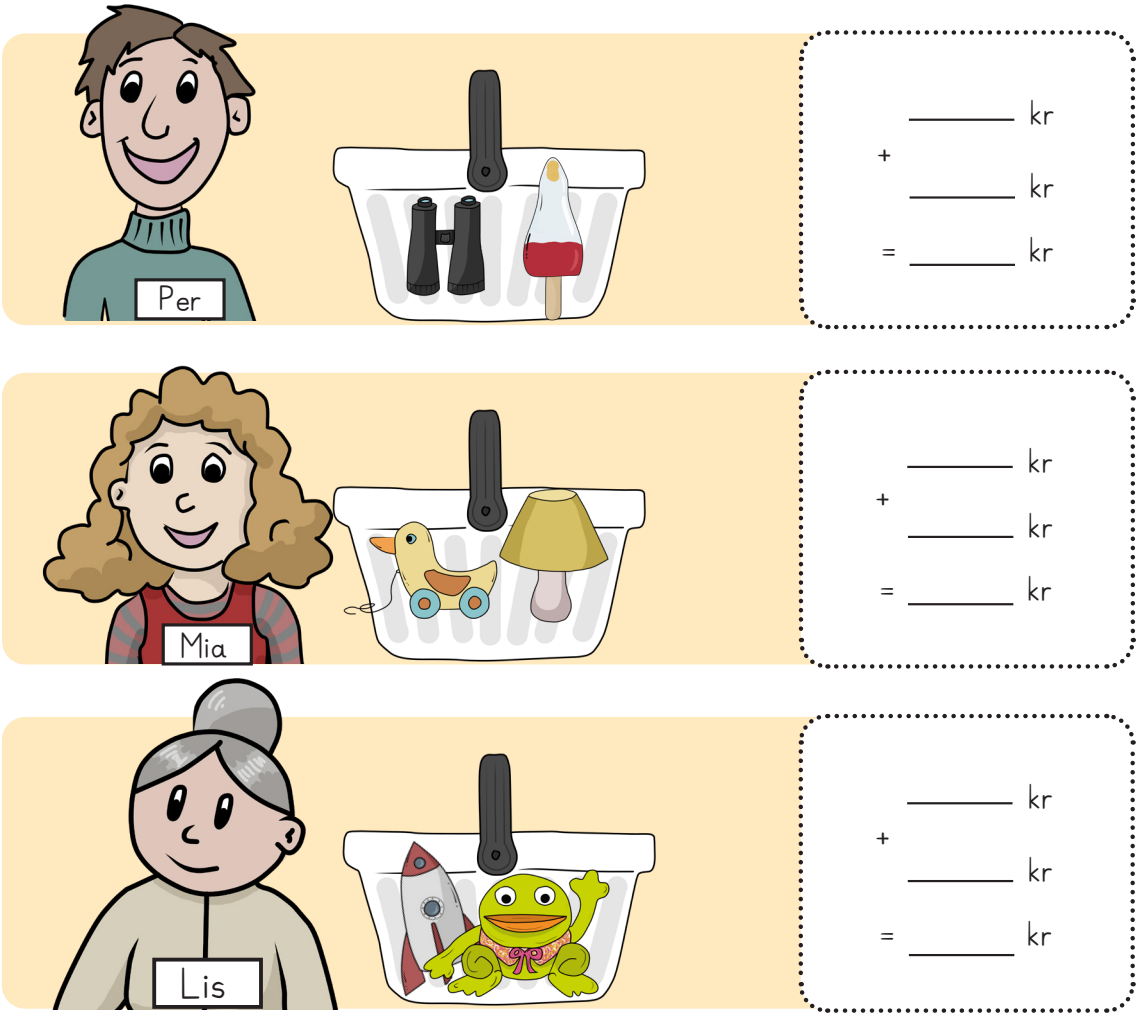

Plus varerne. Hvad skal de betale?

_____ kr
\+ _____ kr
= _____ kr

_____ kr
\+ _____ kr
= _____ kr

_____ kr
\+ _____ kr
= _____ kr

Regn og træk streg.

14-3

22+4

21+10

16+20

21+8

21+9

28+4

17-7

14+20

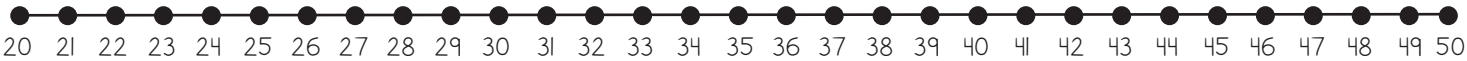

20+15

21+6

35+3

36+9

31+11

38+6

27+6

22+6

40+8

43+7

31+7

Regn og træk streg.

50-3

14-3

14-3

9-2

13-3

13-3

17-7

38-5

20-8

20-8

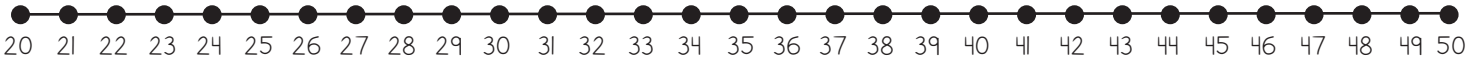

14-3

46-6

9-2

44-3

13-3

17-7

17-7

20-8

9-2

20-8

Hvad giver 40? Sæt streg

25+15 30+5

10+25 30+10

20+15

40 35+5

15+10

30+5

38+2

19+5

32+8

20+9

Hvad giver 20? Sæt streg

15-5 29-9

10-0 26-5

30-10

6-6

20

30-3 19-8

18-2

27-7 25-5

19-3

_____ + _____ = 40

_____ + _____ = 40

_____ + _____ = 40

_____ + _____ = 40

_____ - _____ = 20

_____ - _____ = 20

_____ - _____ = 20

_____ - _____ = 20

Lav regnestykket færdigt

21 + = 33

17 + = 27

6 + = 24

32 + = 50

9 + = 18

25 + = 40

3 + = 23

30 + = 45

8 + = 12

20 + = 30

18 + = 28

13 + = 20

12 + = 32

7 + = 15

Regn og sæt kryds

30 - 4 = 26	ja	nej
20 - 4 = 14	ja	nej
15 - 6 = 9	ja	nej
35 - 5 = 30	ja	nej
20 - 4 = 12	ja	nej
50 - 8 = 36	ja	nej
40 - 4 = 36	ja	nej

Regn og farv æblerne i de rigtige farver.

13+7

14+11

19+6

25+10

15+15

17+3

29+6

15+10

24+6

20+15

19+11

15+5

21+9

17+8

20

25

30

35

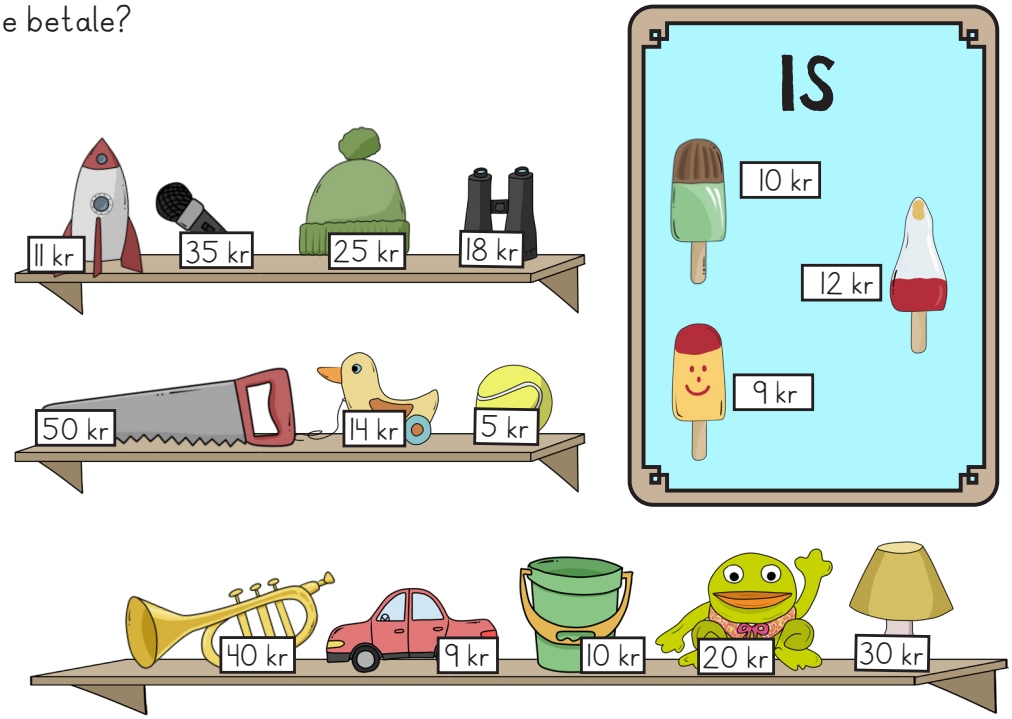

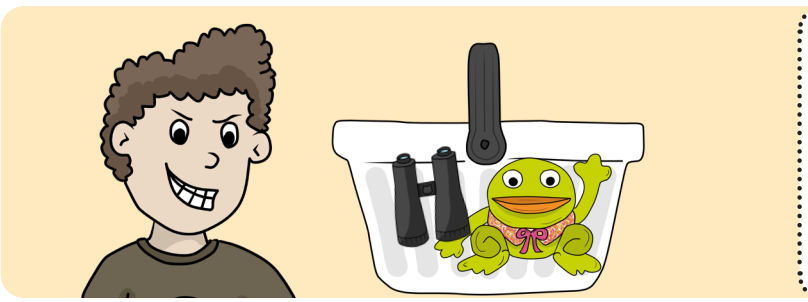

Plus varerne. Hvad skal de betale?

_____ kr
\+ _____ kr
= _____ kr

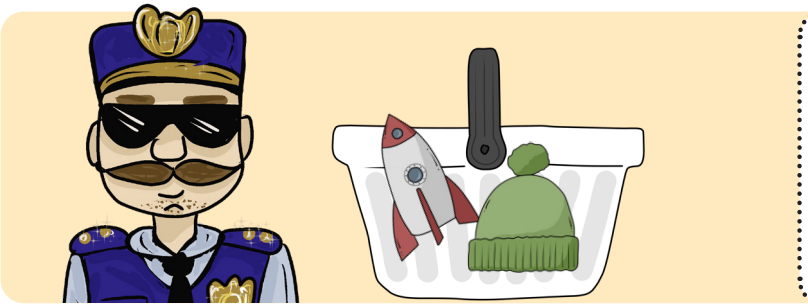

_____ kr
\+ _____ kr
= _____ kr

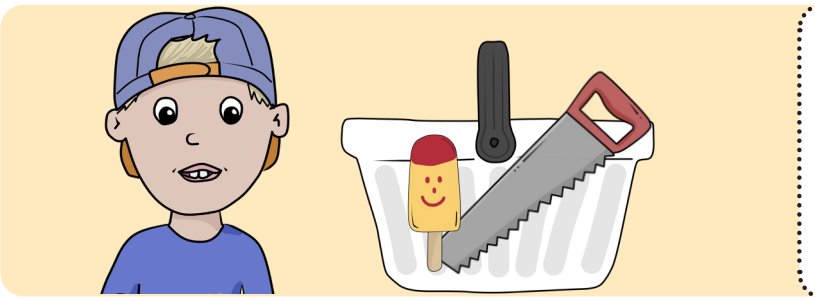

_____ kr
\+ _____ kr
= _____ kr

Er regnestykket rigtigt? Regn og farv.

14+5=20	17-7=11	25-10=15	13+5=19	14-7=6
15+5=25	9+9=18	10-7=3	16+5=21	15-10=8
12+8=20	13-7=6	18-11=5	12+5=17	18-7=11
17-7=8	8+8=16	12-6=6	5+8=13	10+5=17
18-3=12	7+11=12	14-7=7	13+7=19	19-4=11

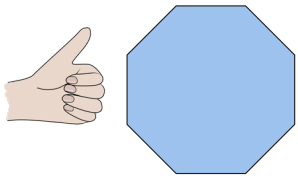

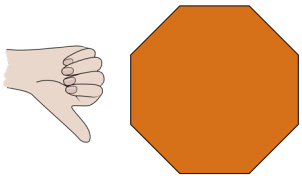

Mål og skriv. Hvor lange er figurernes linjer i alt?

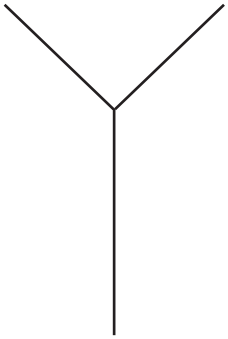

2 + 2 + 3 = 7 cm

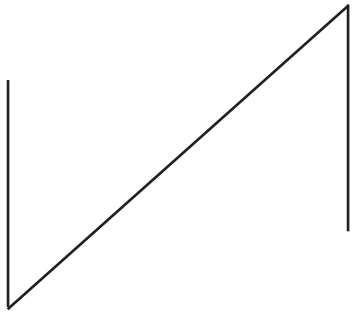

+ + = cm

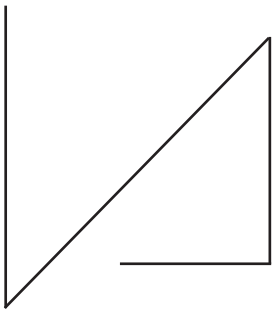

+ + + = cm

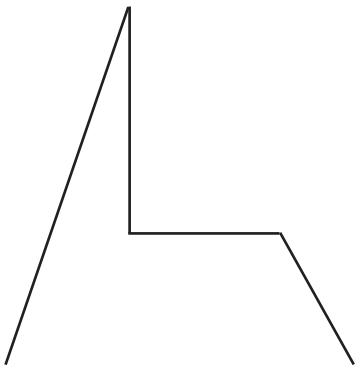

+ + + = cm

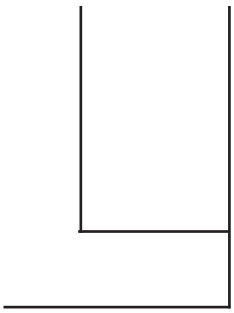

+ + + = cm

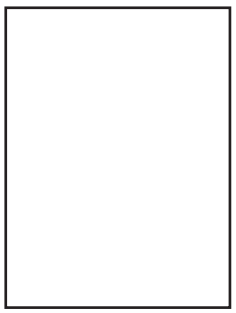

+ + + = cm

Mål dine ting på det længste stykke. Hvad er længst?

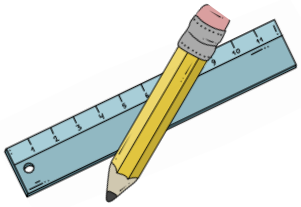

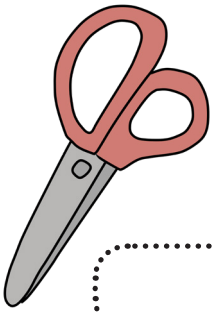

cm

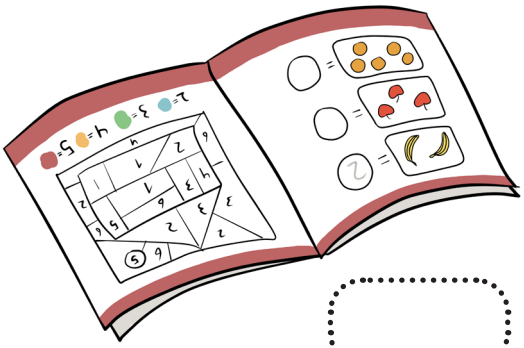

cm

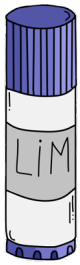

cm

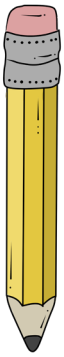

cm

Mål andre ting.

Jeg har målt: = cm

Jeg har målt: = cm

Jeg har målt: = cm

Jeg har målt: = cm

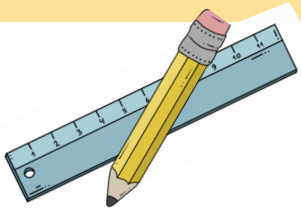

Tegn linjerne færdige.

14 cm

■.....

12 cm

■.....

5 cm

■.....

15 cm

■.....

9 cm

■.....

17 cm

■.....

13 cm

■.....

Mål og skriv. Hvor lange er figurernes linjer i alt?

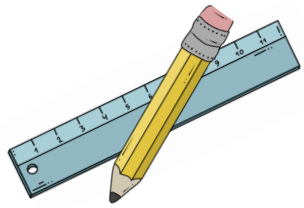

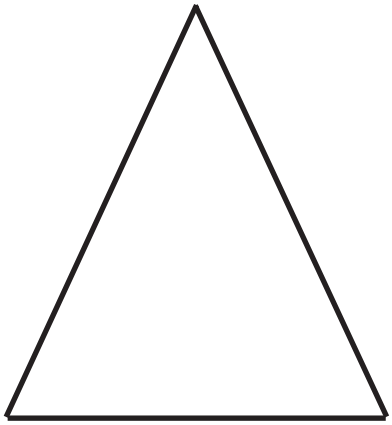

6 + 6 + 5 = 17 cm

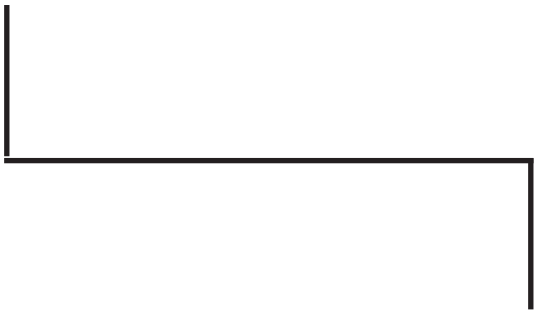

+ + = cm

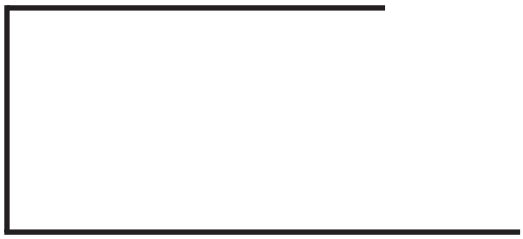

+ + = cm

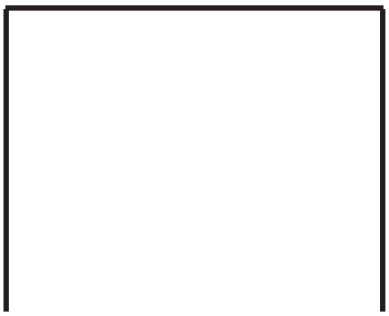

+ + = cm

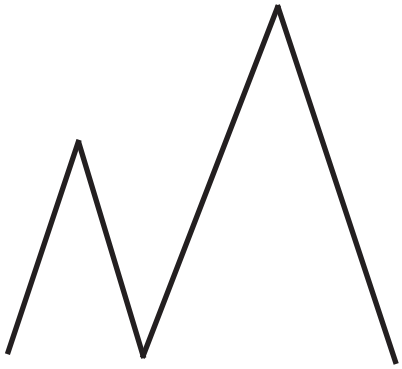

+ + + = cm

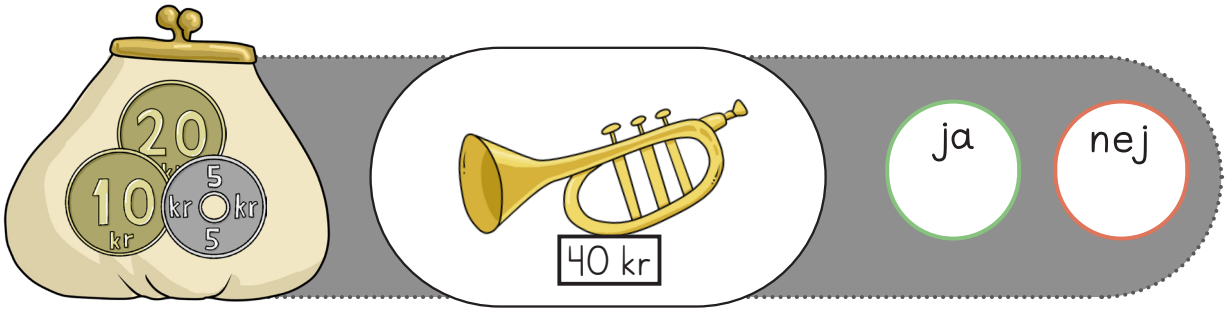

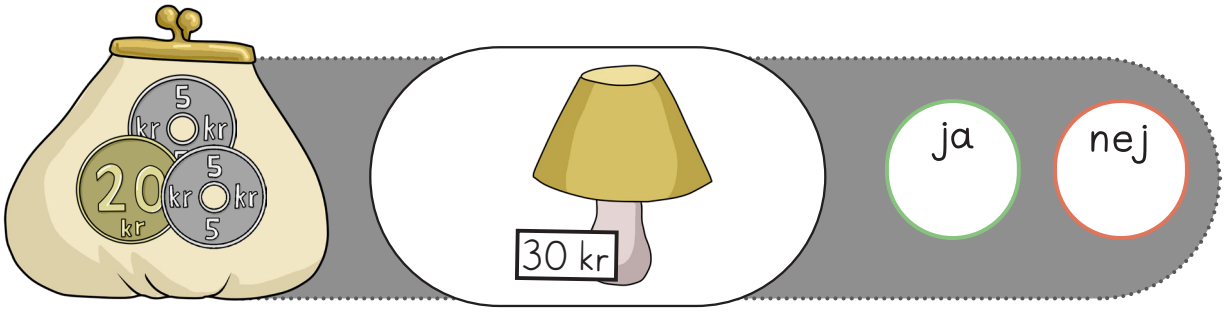

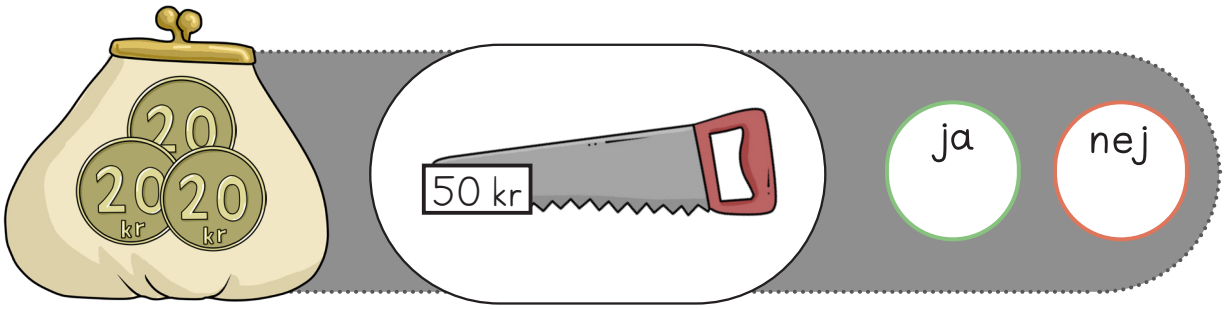

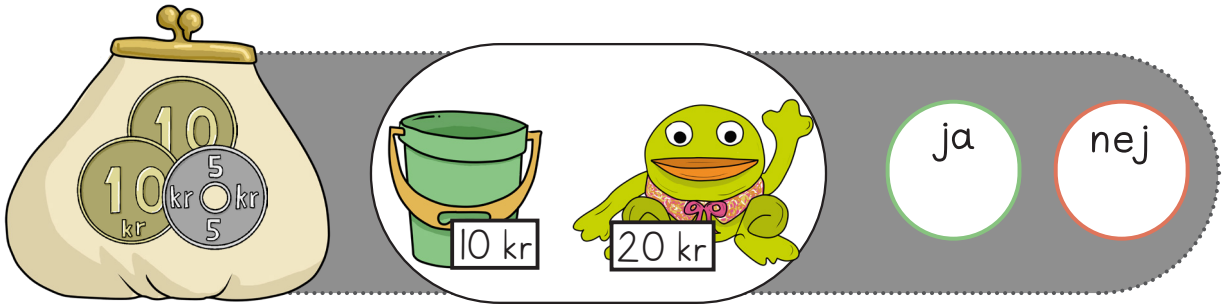

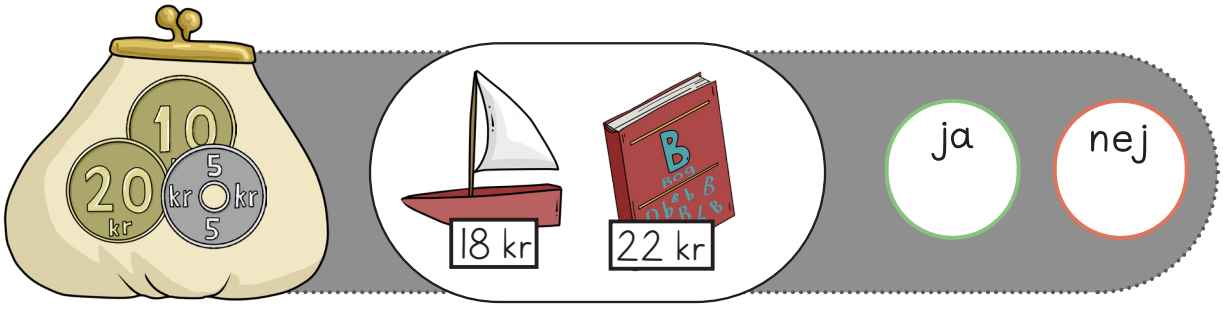

Har du penge nok?

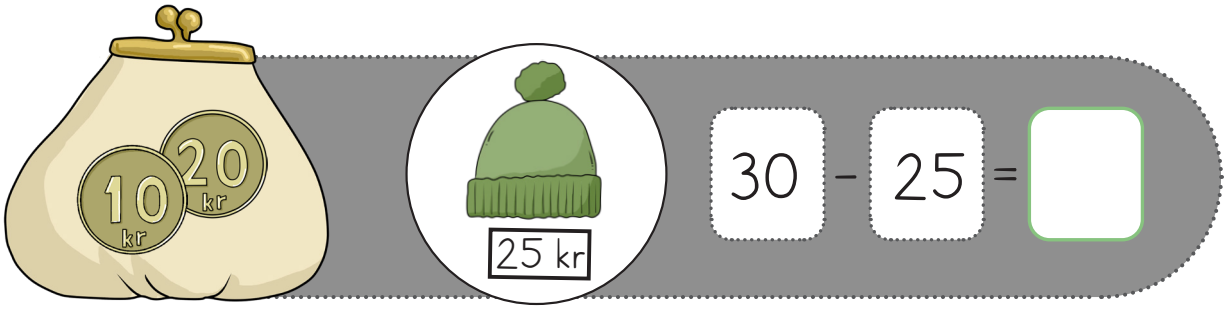

Hvad skal du have tilbage?

30 – 25 = ☐

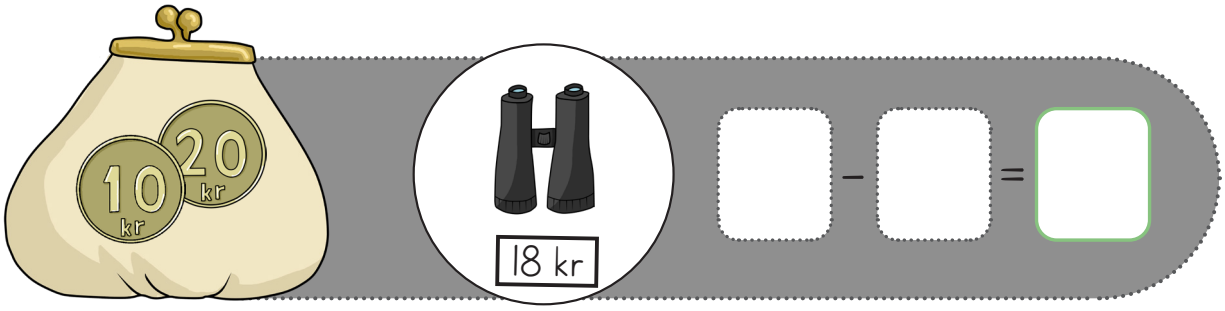

☐ – ☐ = ☐

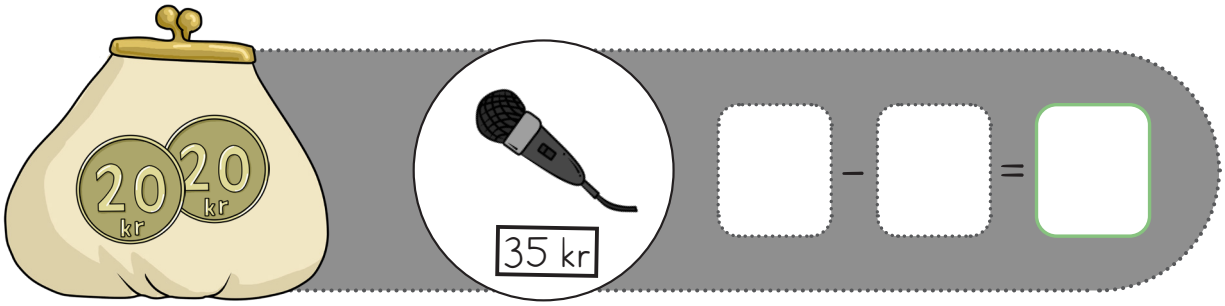

☐ – ☐ = ☐

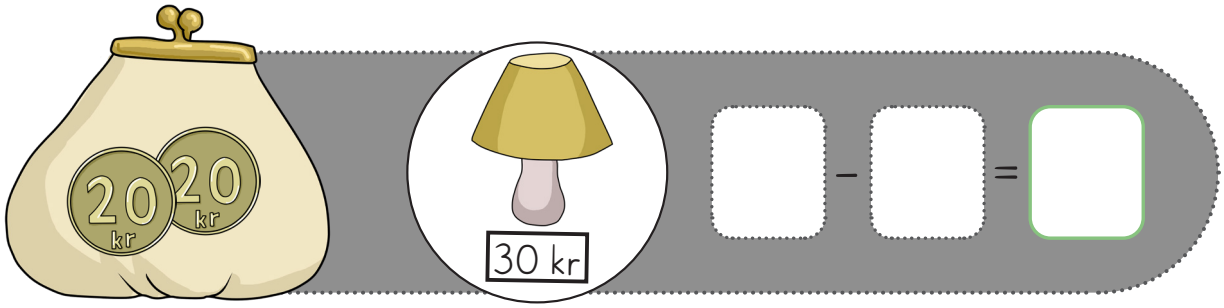

☐ – ☐ = ☐

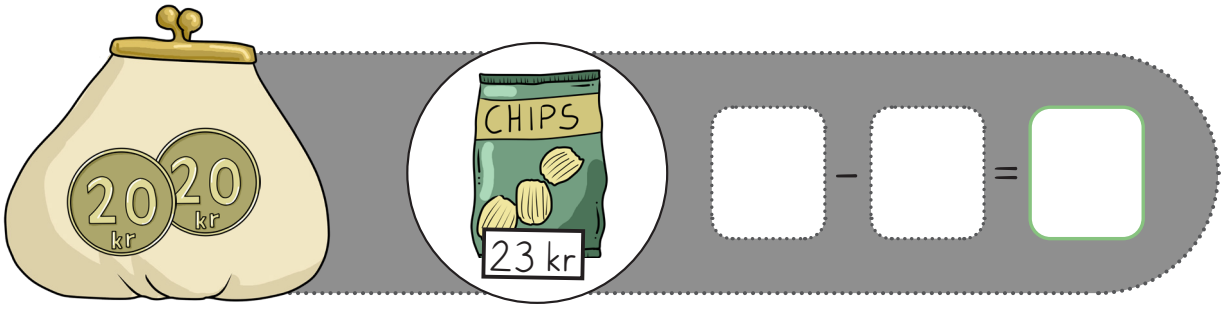

☐ – ☐ = ☐

Plus tallene. Både lodret og vandret.

SÅDAN GØR DU

8	+	3	=	11
+		+		
5	+	9	=	14
=		=		
13		12		

14	11	
20	13	
		+

25	15	
25	8	
		+

40	25	
9	11	
		+

35	15	
10	25	
		+

20	30	
9	15	
		+

18	30	
20	17	
		+

17	13	
17	20	
		+

Minus tallene. Både lodret og vandret.

SÅDAN GØR DU

8	−	3	=	5
−		−		
5	−	2	=	3
=		=		
3		1		

25	15	
12	11	
		−

40	25	
20	10	
		−

31	11	
20	8	
		−

28	14	
18	7	
		−

50	30	
25	20	
		−

45	20	
25	15	
		−

35	15	
15	9	
		−

Fortsæt mønstret

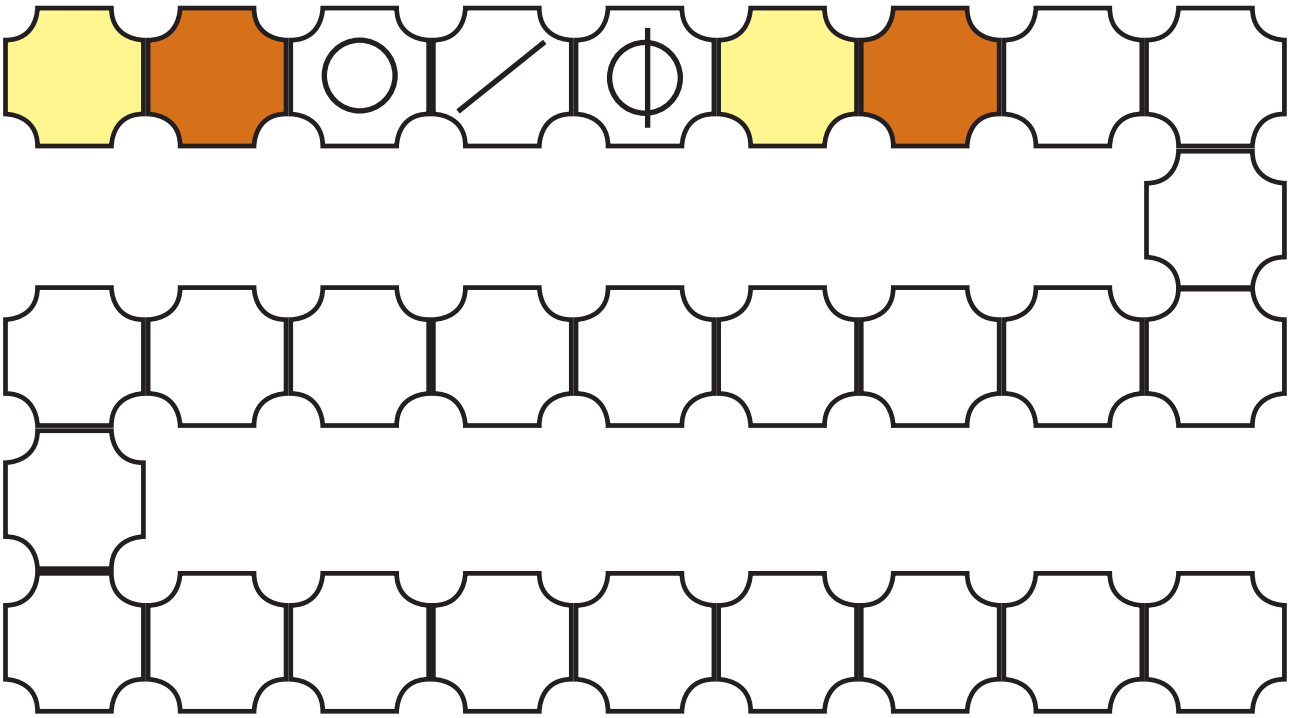

Fortsæt mønstret

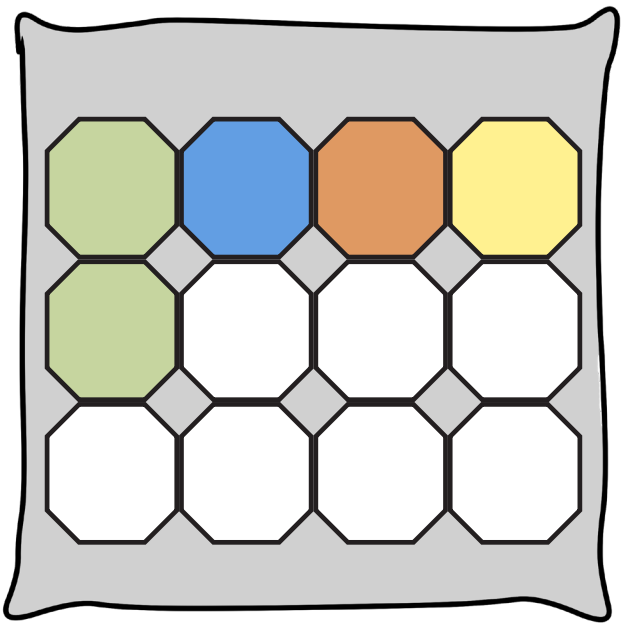

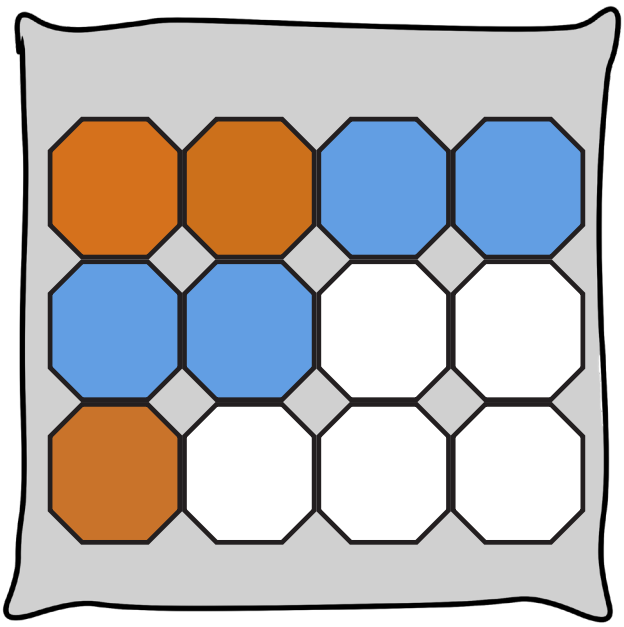

Fortsæt mønstret

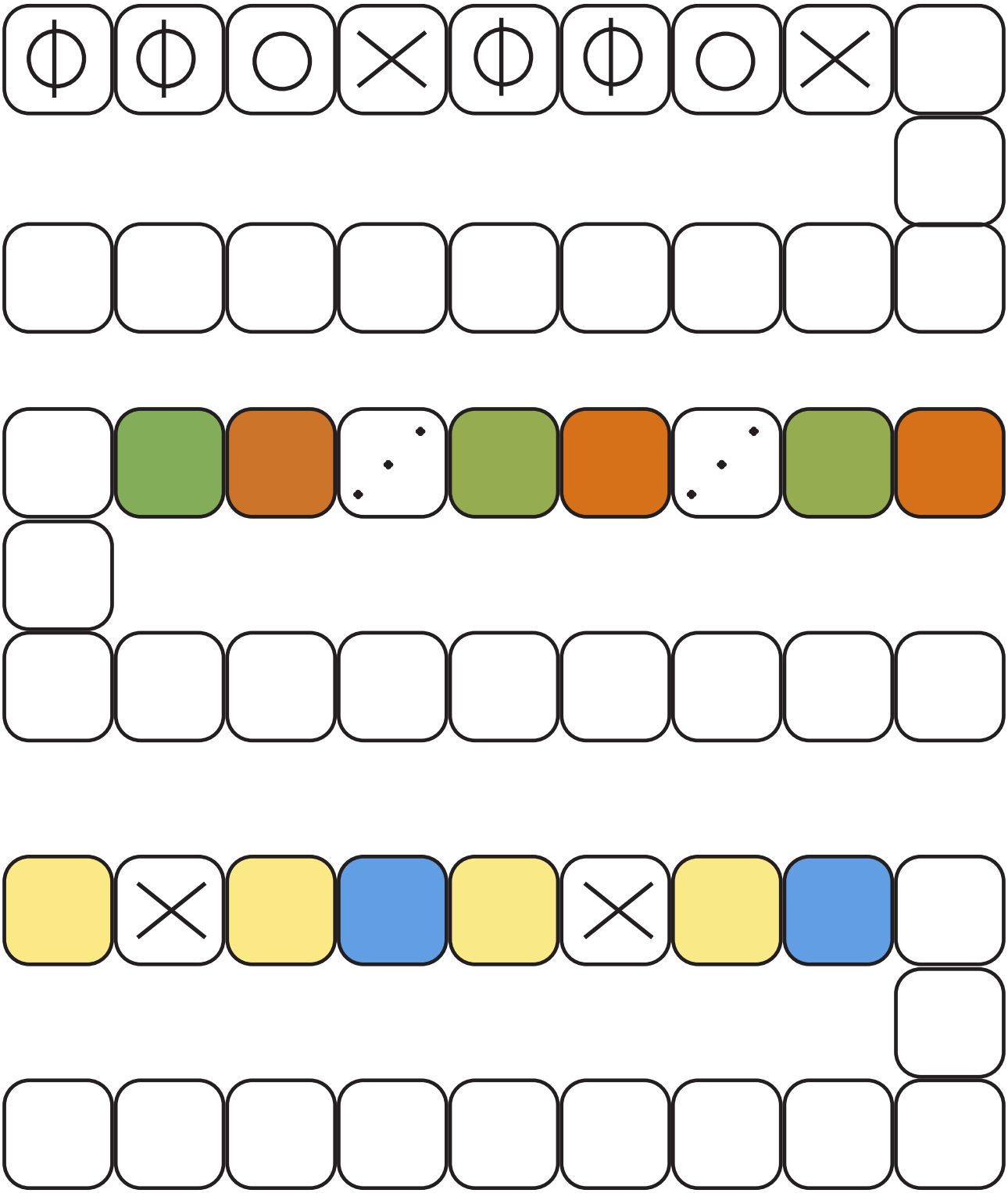

Fortsæt mønstrene

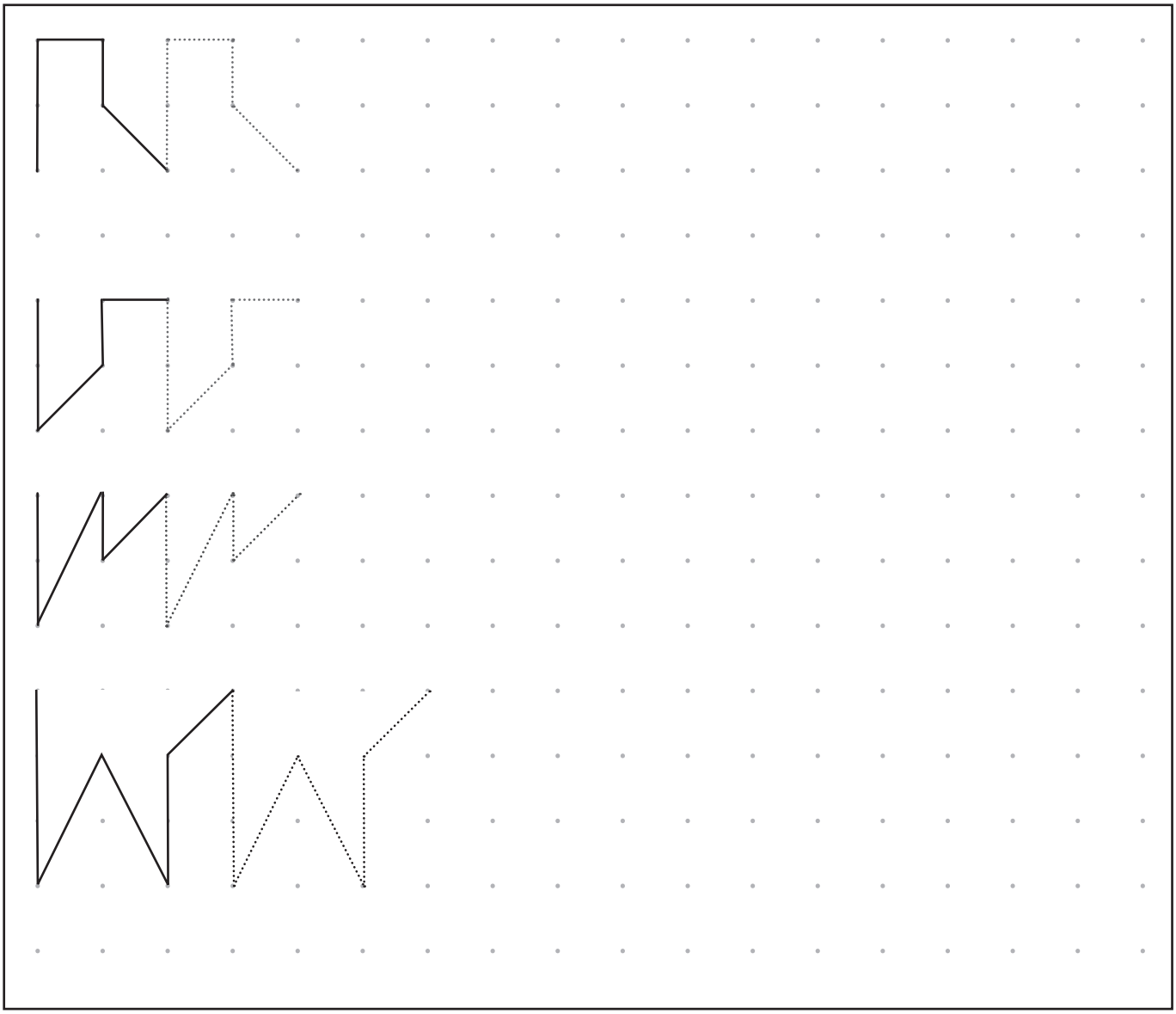

Lav dit eget mønster

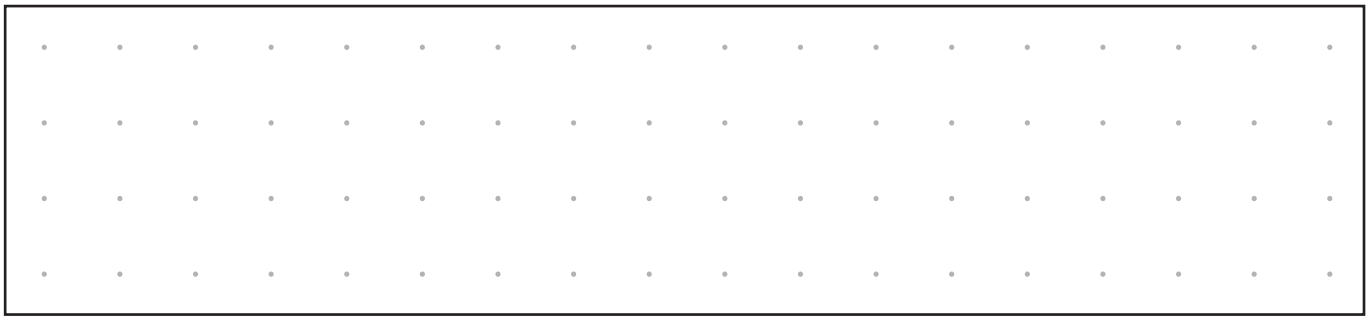

Ram tallerknerne med **ulige** tal. Sæt kryds over dem.

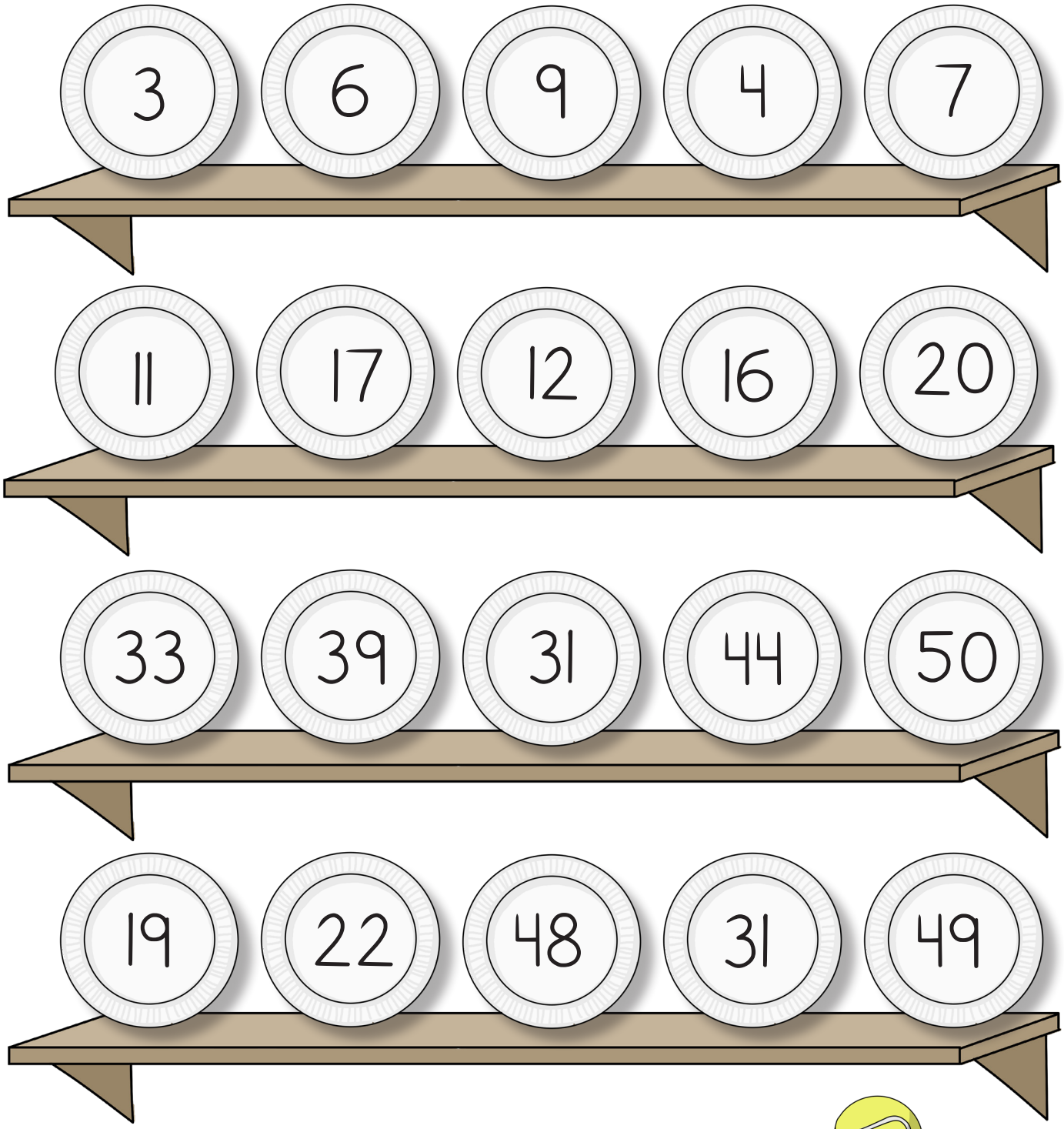

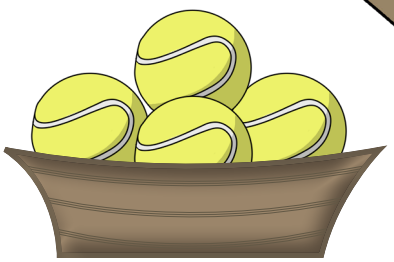

PingoMat
Forlaget Pingo

Lav regnestykket færdigt

25 - = 18	30 - = 15
50 - = 35	45 - = 20
28 - = 18	48 - = 30
34 - = 20	19 - = 9
18 - = 9	26 - = 12
49 - = 40	50 - = 42
21 - = 10	17 - = 8

Lav regnestykket færdigt

16 + = 26

31 + = 45

23 + = 35

40 + = 50

25 + = 40

15 + = 30

35 + = 48

17 + = 27

18 + = 30

22 + = 26

34 + = 40

19 + = 39

18 + = 9

26 + = 34

Hvad giver det samme? Sæt streg mellem æbler, der giver det samme.

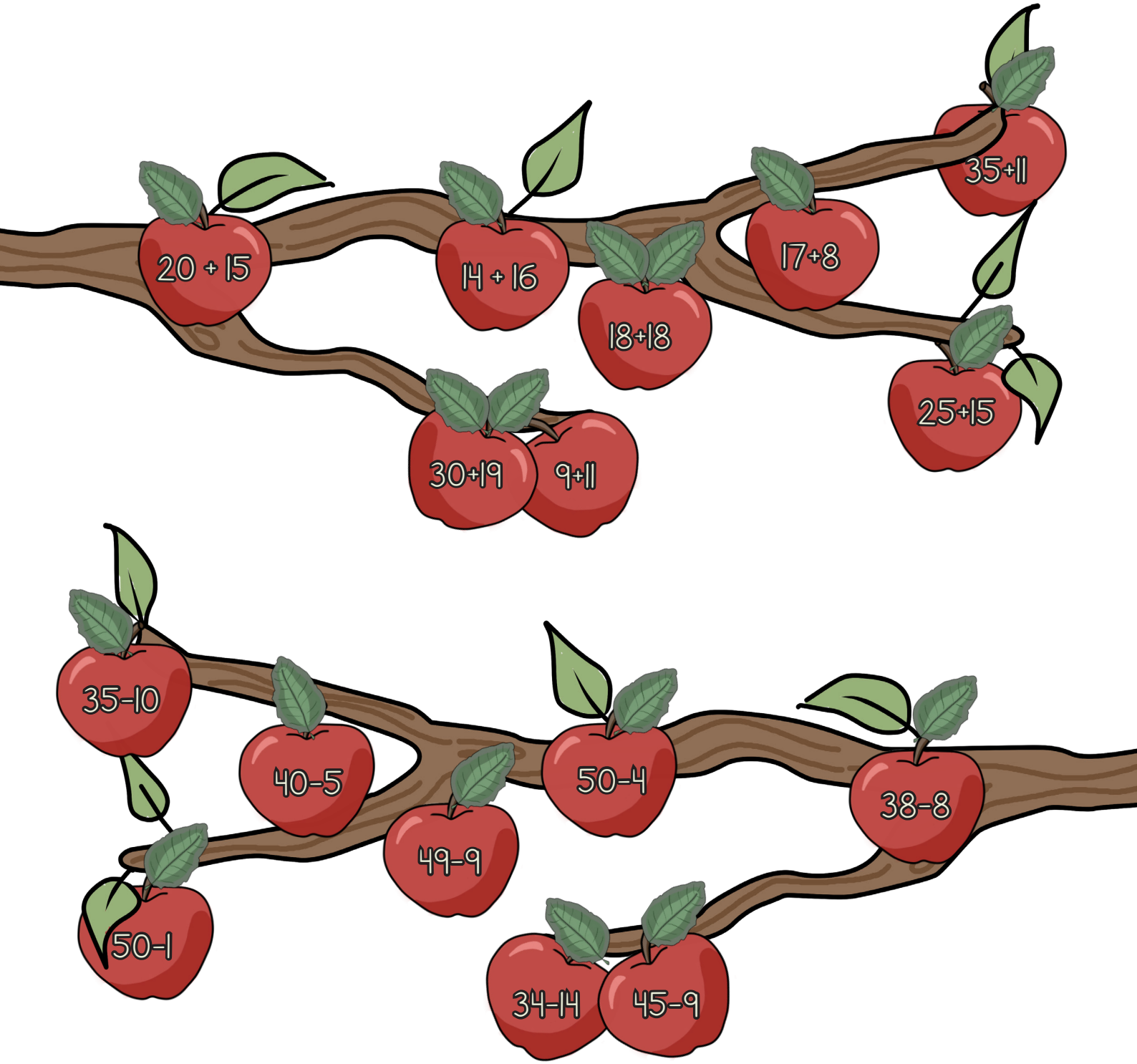

Hvad giver det samme? Sæt streg mellem æbler, der giver det samme.

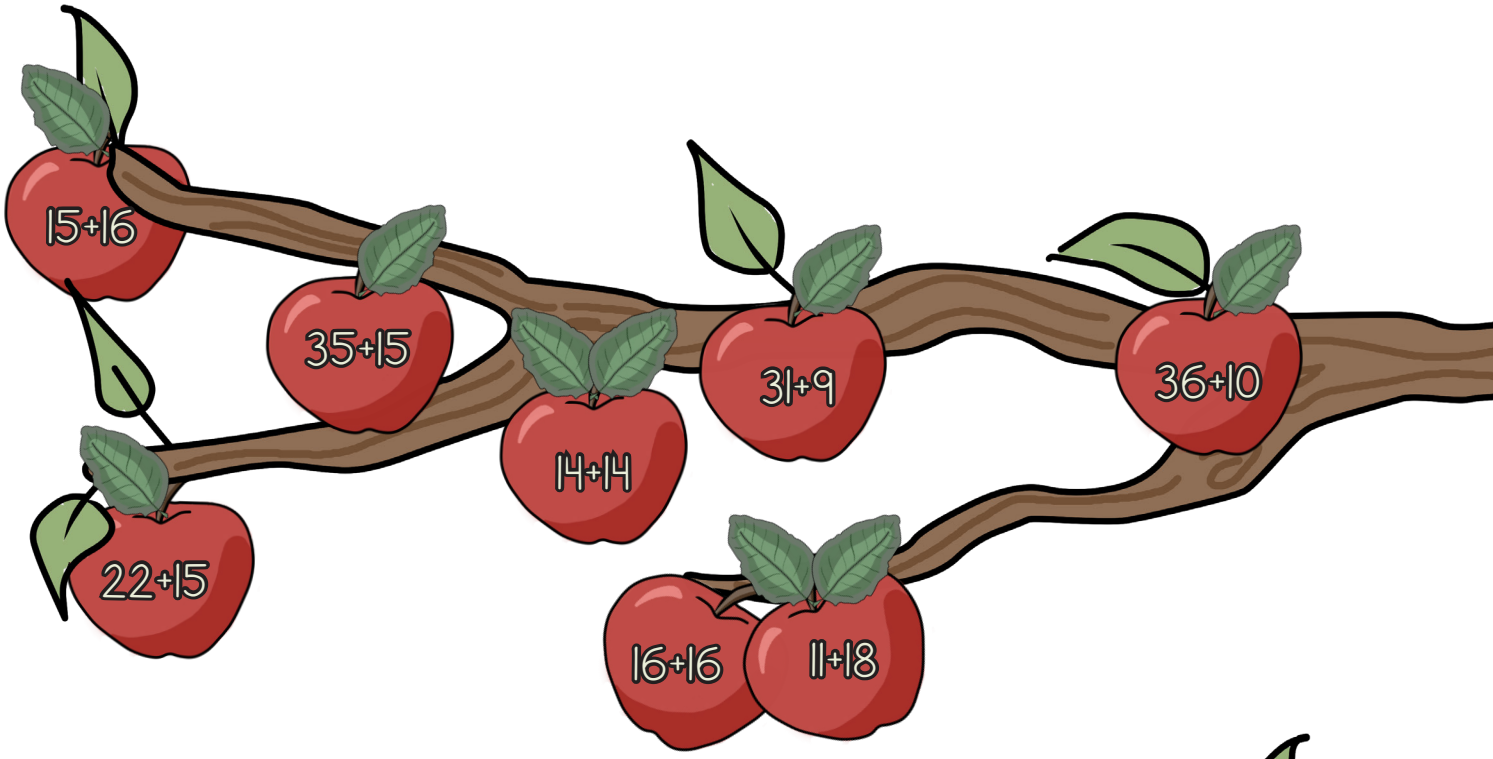

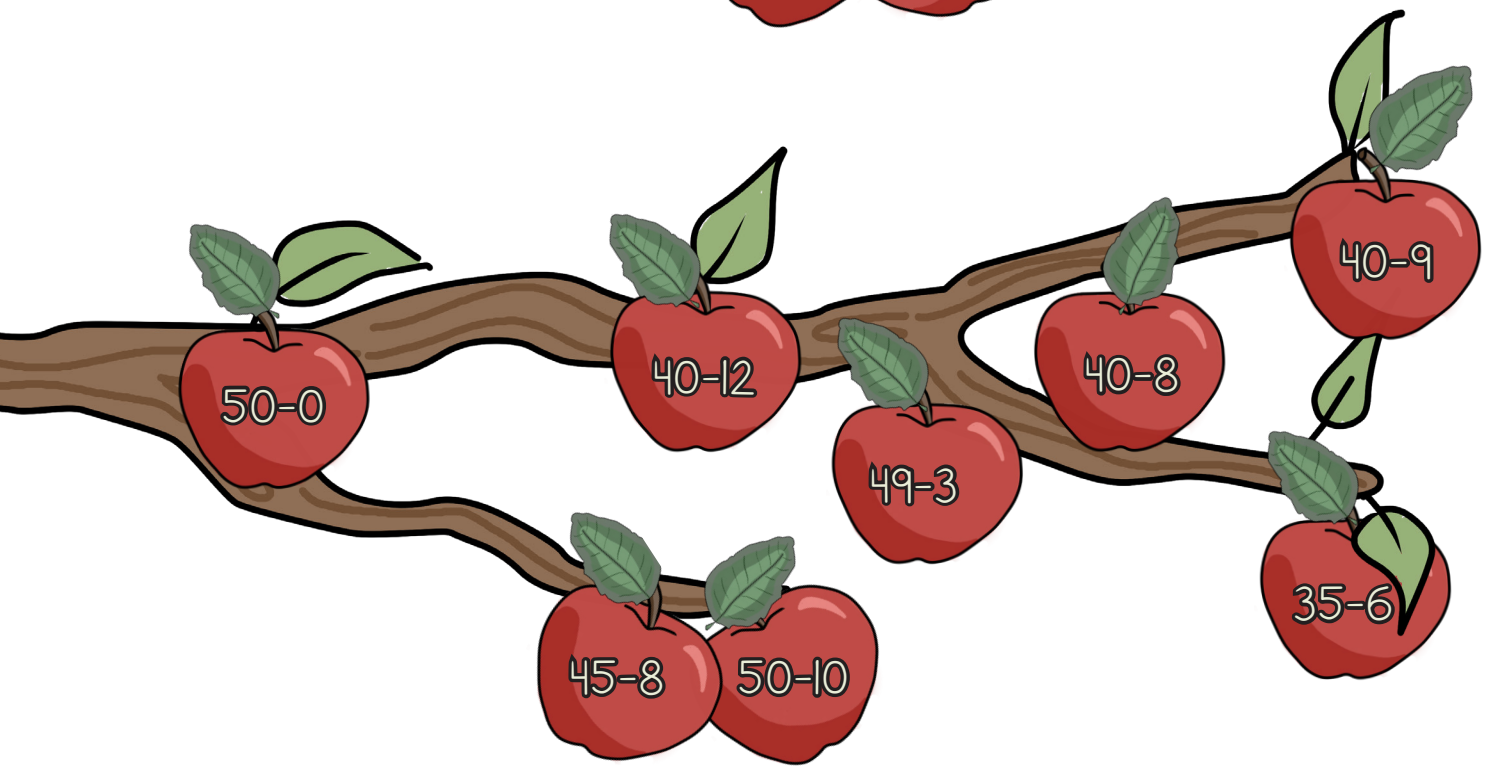

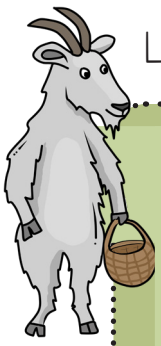

Labyrint. Gå kun på **lige** tal

2	5	27		11	47	37	32	46	8
4		33					20		14
8	12	20		2	48	50	6		28
		26	45	16					42
13	15	6		44	36	22		36	32
27		30	34			10	13	16	
19			16	40	18	28		4	18
7	5	35	49						10
31			45	33	1	20	34	14	48
25	47	3	15			50			

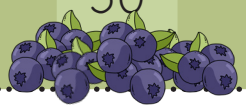

Gå kun på regnestykker, der giver 12

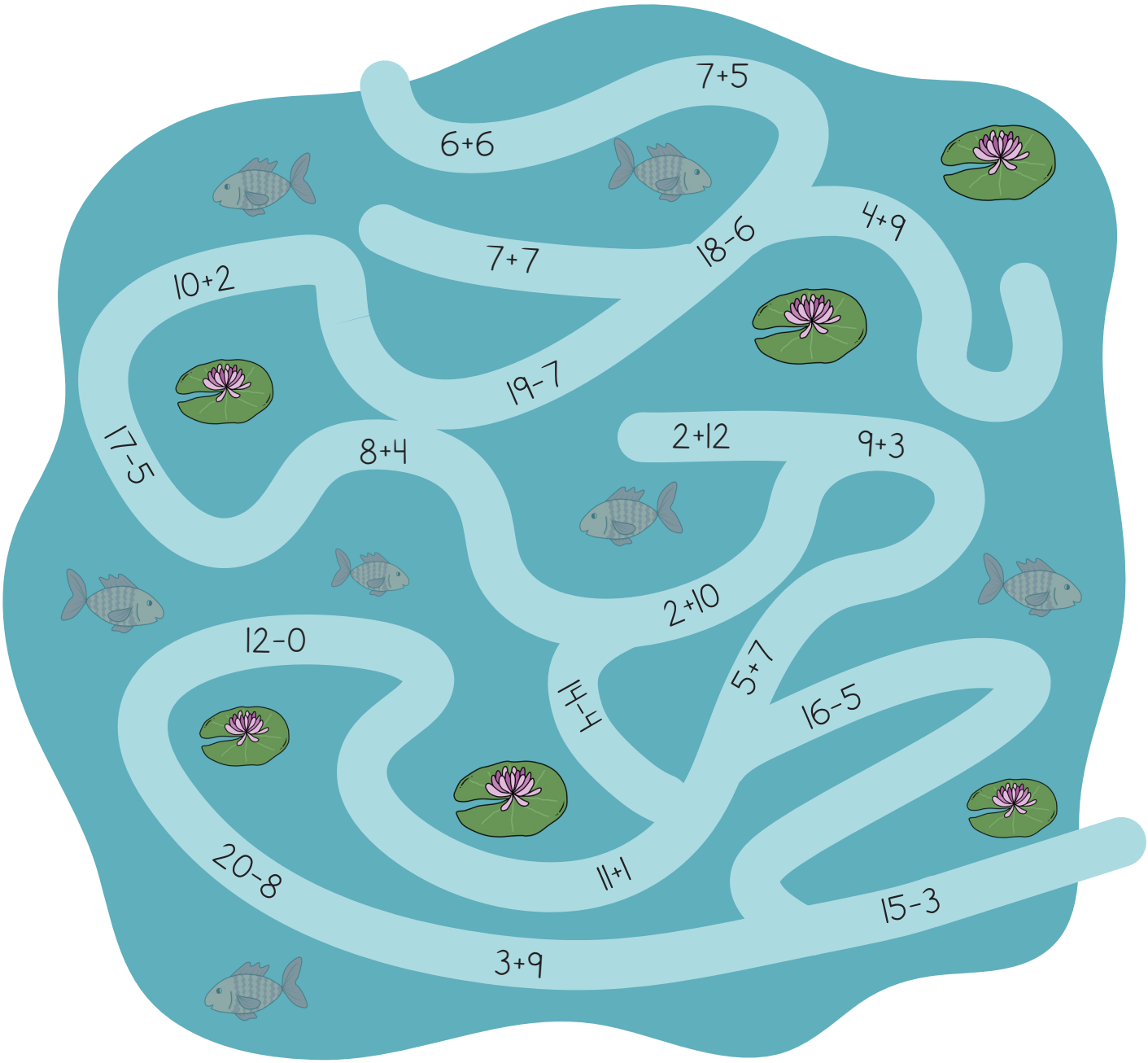

Hvor mange regnestykker giver IKKE 12? _____

Spejl figurerne.

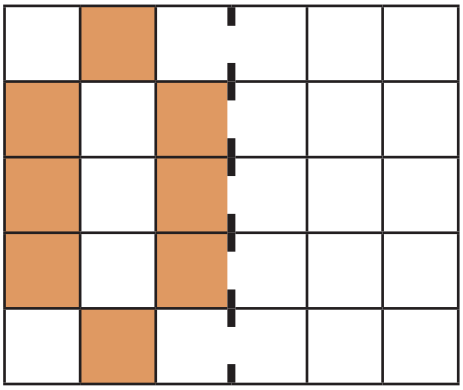

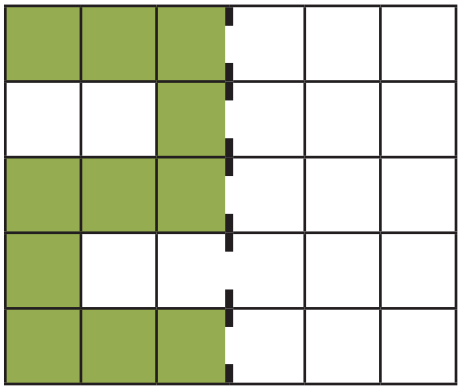

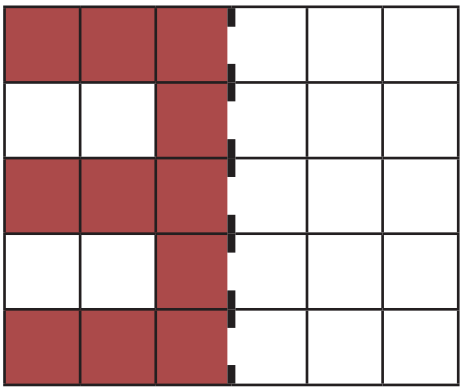

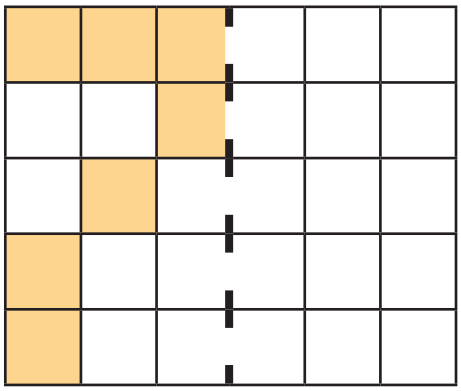

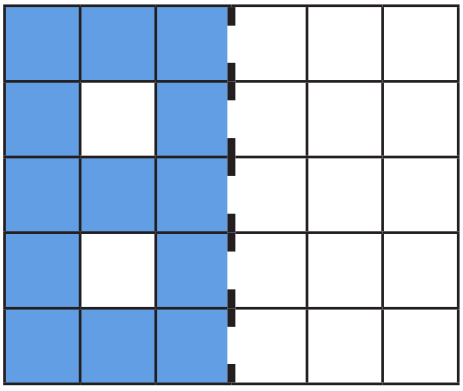

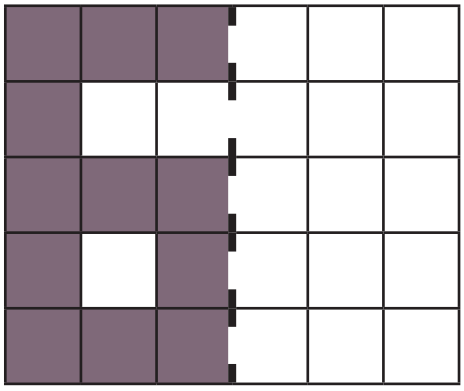

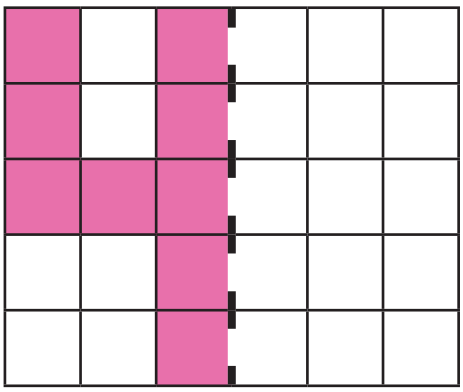

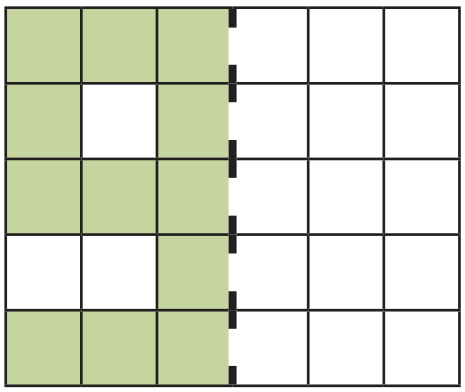

Spejl figurerne.

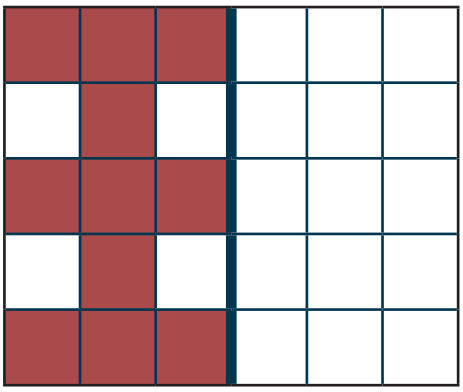

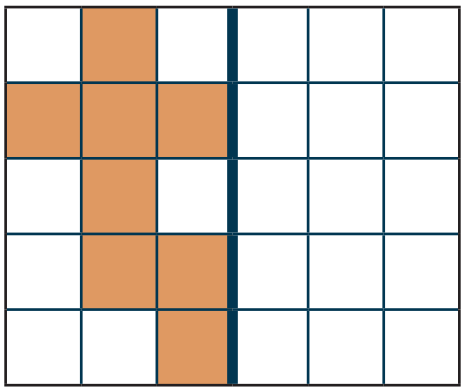

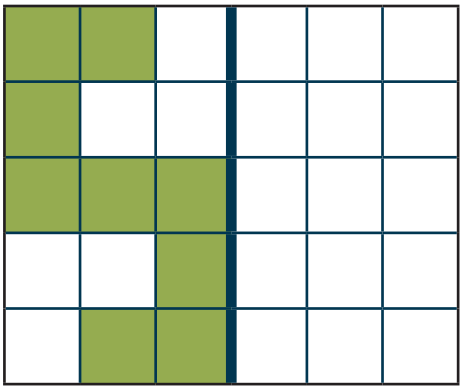

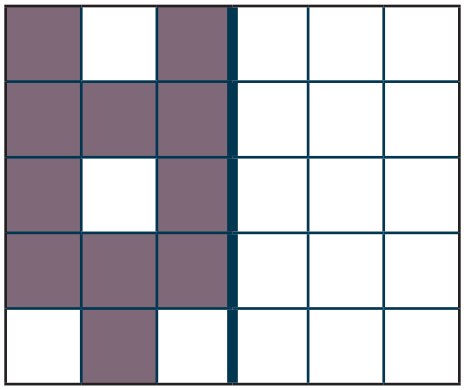

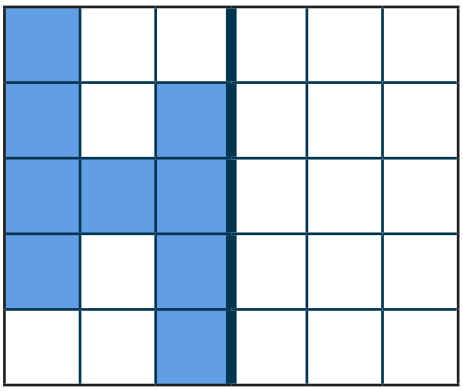

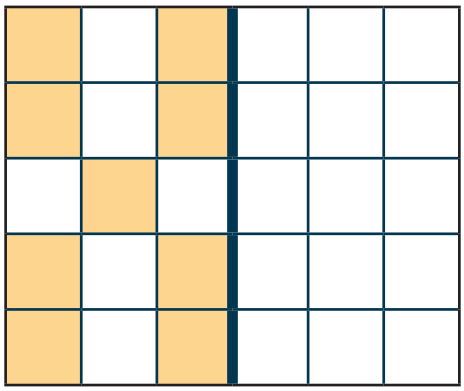

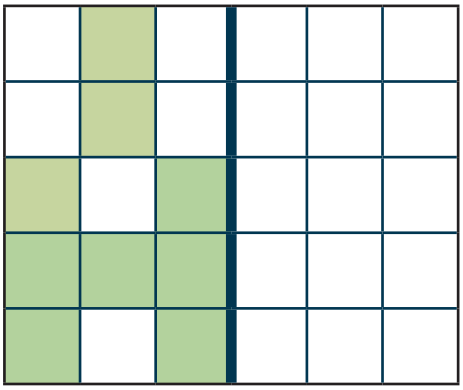

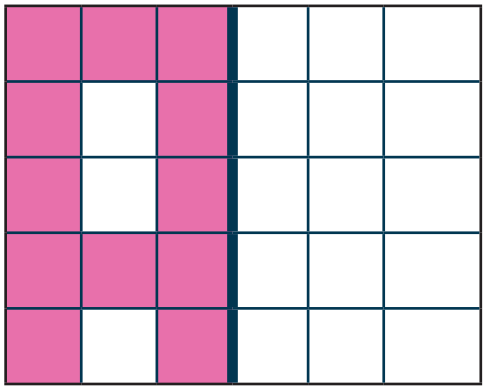

Hvad skal du betale? Farv mønterne.

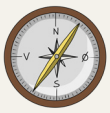

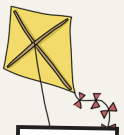

34 kr

1 1 2 2

5 5 5

10 10 10 10

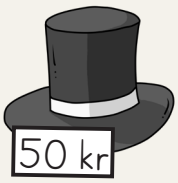

27 kr

1 1 2 2

5 5 5

10 10 10 10

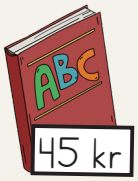

50 kr

1 1 2 2

5 5 5

10 10 20 20

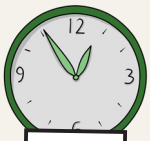

45 kr

1 1 2 2

5 5 5

10 10 20 20

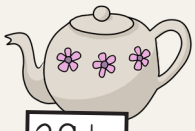

36 kr

1 1 2 2

5 5 5

10 10 10 10

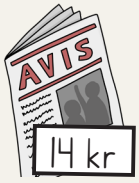

29 kr

1 1 2 2

5 5 5

10 10 10 10

14 kr

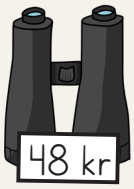

1 1 2 2

5 5 5

10 10 20 20

48 kr

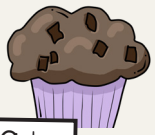

1 1 2 2

5 5 5

10 10 10 10

19 kr

1 1 2 2

5 5 5

10 10 10 10

Hvilke mønter skal jeg bruge? Sæt kryds.

23 kr

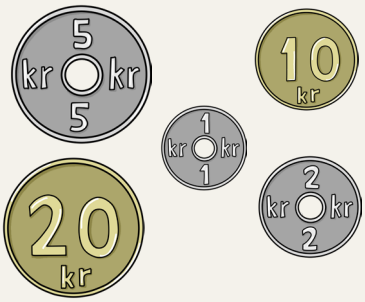

30 kr

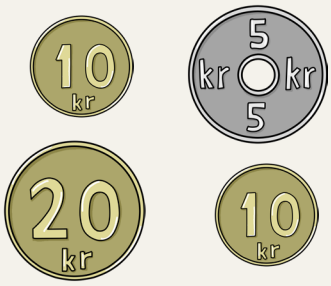

38 kr

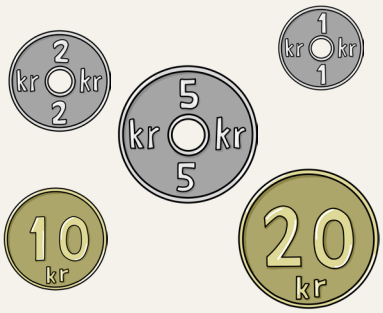

28 kr

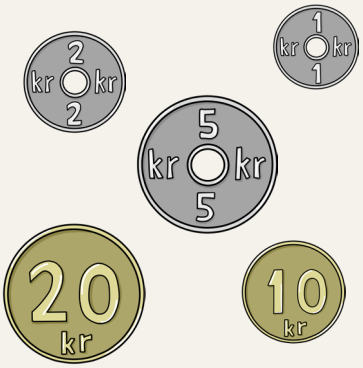

39 kr

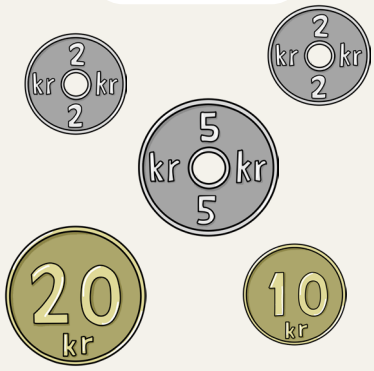

47 kr

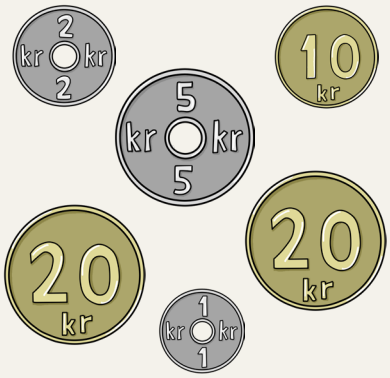

50 kr

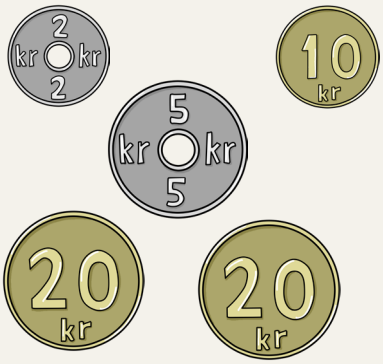

35 kr

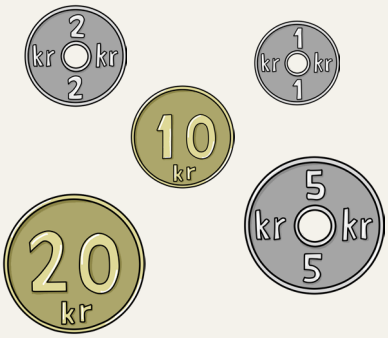

41 kr

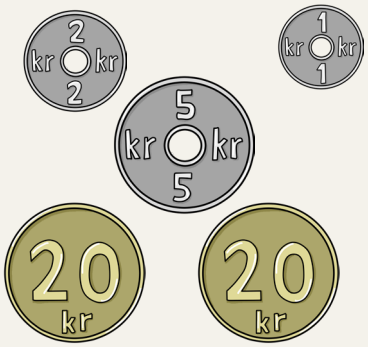

Regn på kryds og tværs.

15	+	8	=	23				
				−		−		
			+	10	=	17		
				=		=		
19	−	6	=		+	3	=	
+				+				+
11		14		7	+		=	20
=		−		=				=
	−	10	=	20				36
		=						
15	−		=					

Regn på kryds og tværs.

14	−	7	=	7				
+		+						
	+	14	=	20	−		=	15
=		=		−				+
20						40		25
		−		=				=
	−	11	=	3	+	37	=	
		=				=		
5	+		=			3		

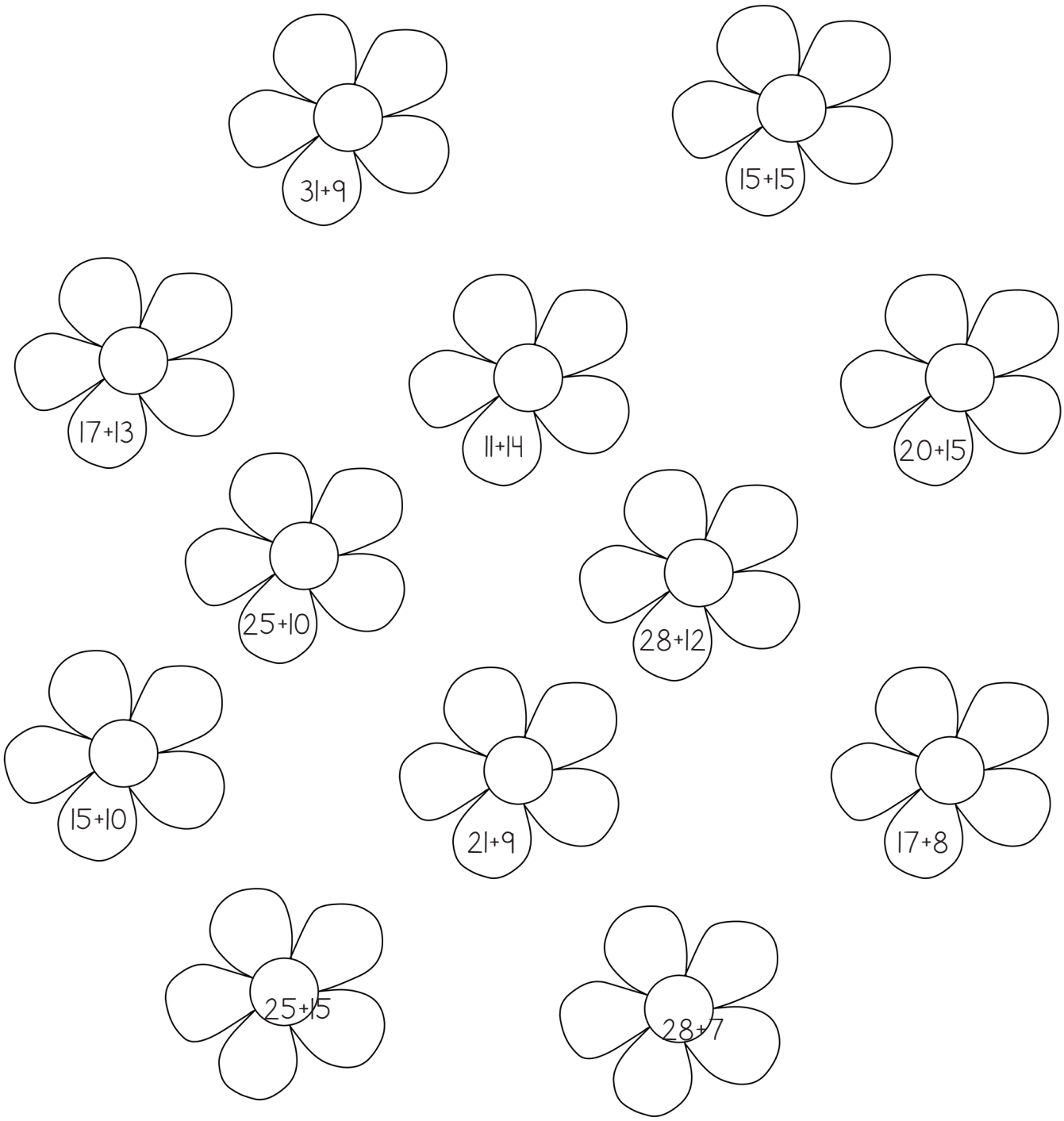

Regn og farv blomsterne i de rigtige farver.

25 30 35 40